Werkstuk 23 Memo

Maandag 4-05-2020

3 D voorwerpe

Nette

Vraag 1: Pas die 3D voorwerp in kolom A by die korrekte Net in kolom B. Skryf jou antwoord in kolom C.

Kolom A	Kolom B	Kolom C
1. 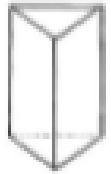	a.	1. c
2. 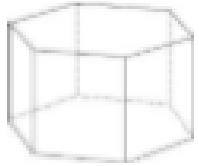	b. 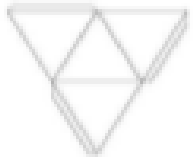	2. f
3. 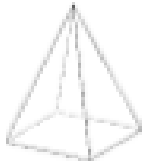	c. 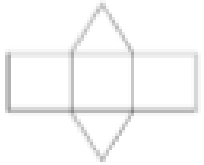	3. a
4. 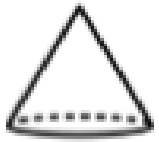	d. 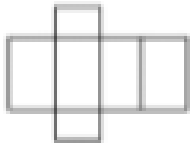	4. e
5. 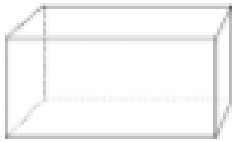	e. 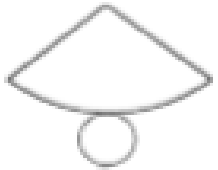	5. d
6. 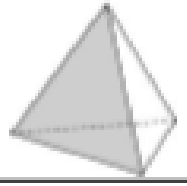	f. 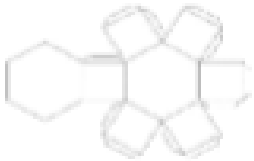	6. b

Vraag 2:

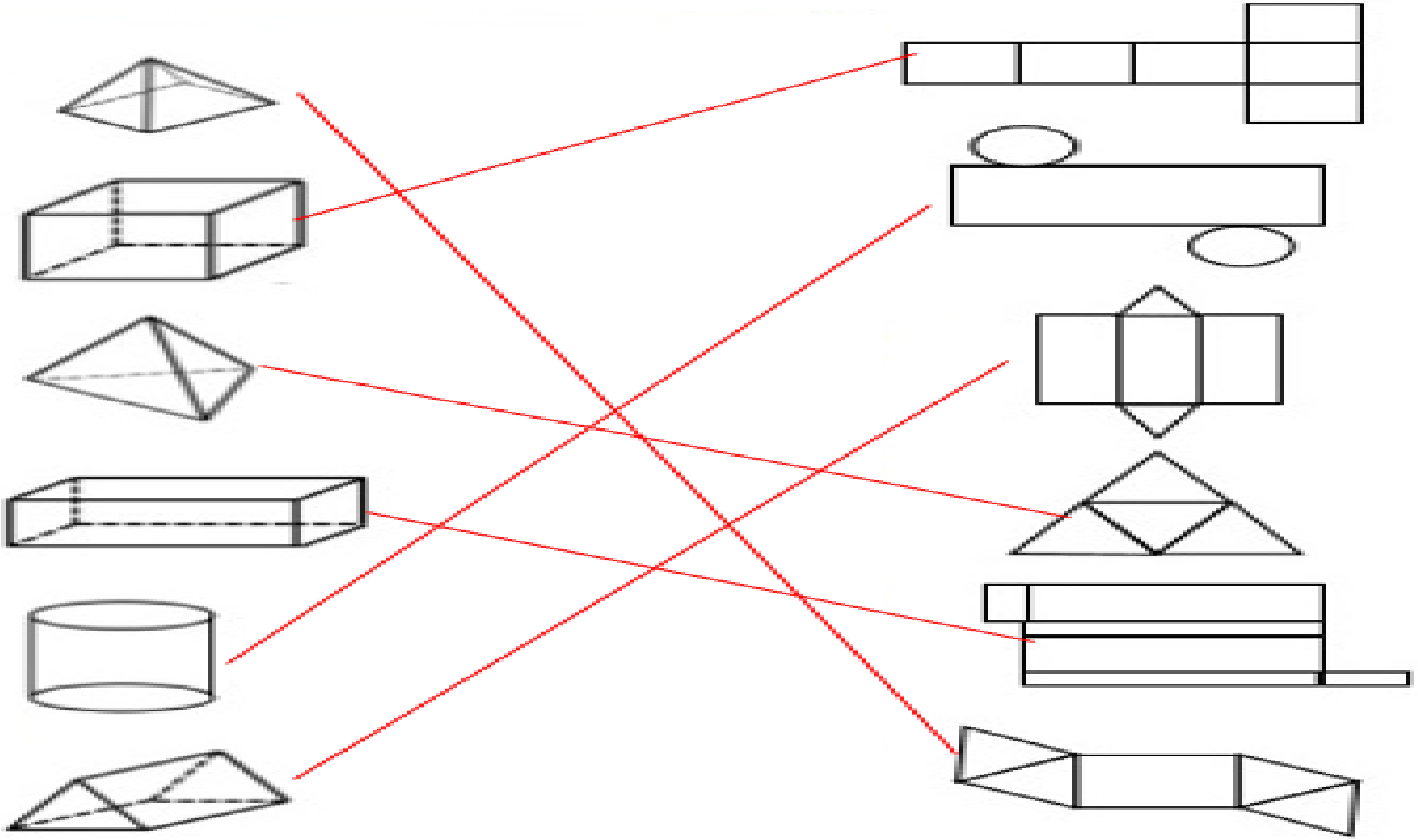

Verbind die 3-D voorwerp met die net wat die voorwerp sal bou.

Vraag 3: Kyk na die woordebank en benoem elke net.

Driehoekige prisma	Reghoekige prisma	Silinder
Vierkantige basis piramiede	Seshoekige prisma	Kubus
Seshoekige piramiede	Tetrahedron	Keël

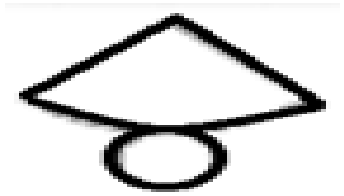	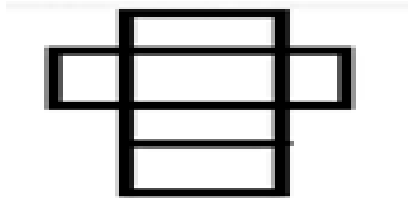	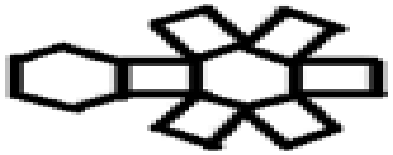
Keël	Reghoekige prisma	Seshoekige prisma
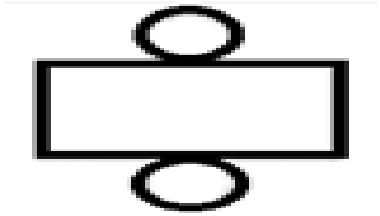	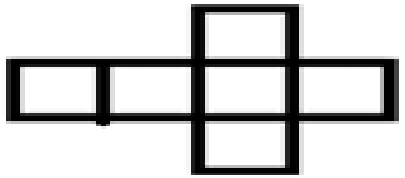	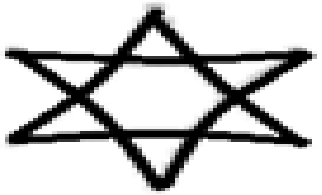
Silinder	Kubus	Seshoekige piramiede
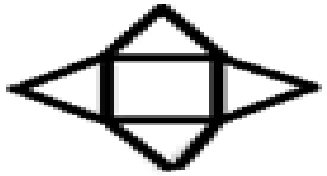	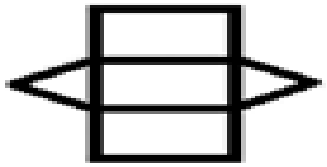	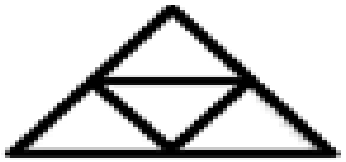
Vierkantige basis piramiede	Driehoekige prisma	Tetrahedron

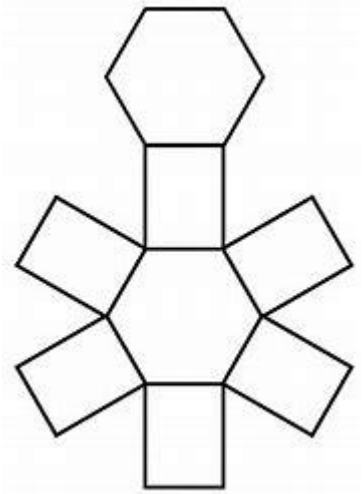

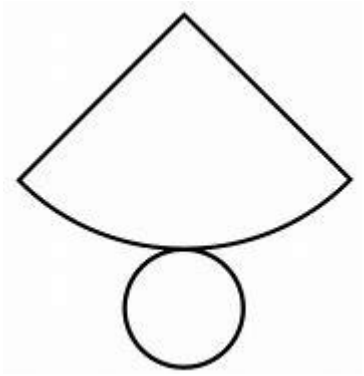

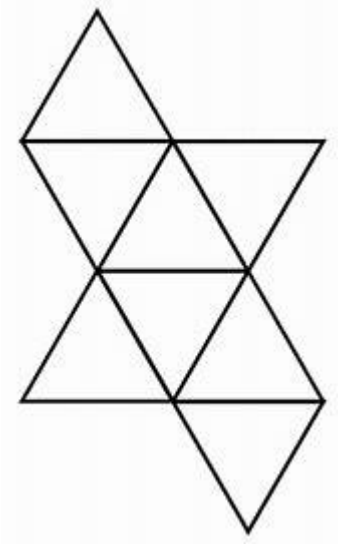

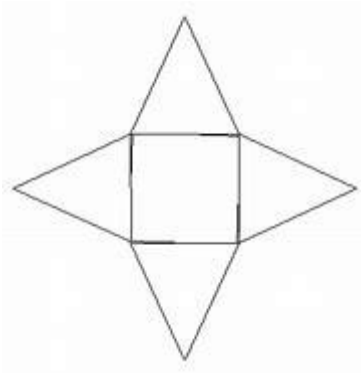

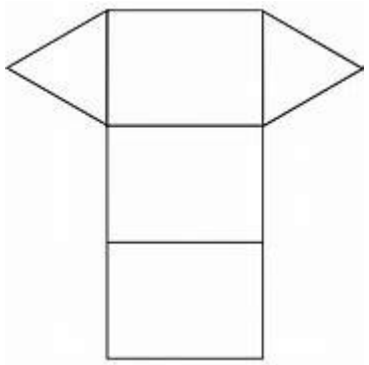

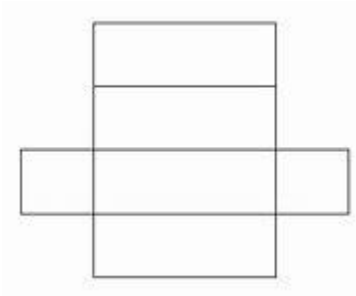

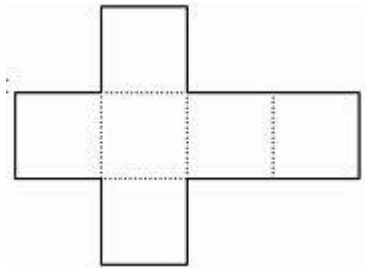

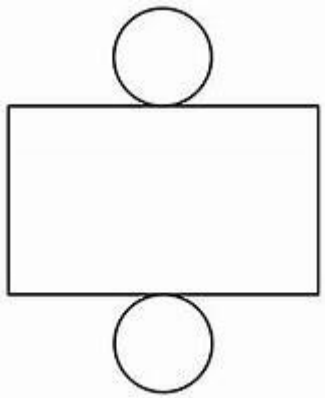

<u>Vraag</u> 4. Knip die volgende nette uit en vou hulle.